Let's Subtract!

math for money

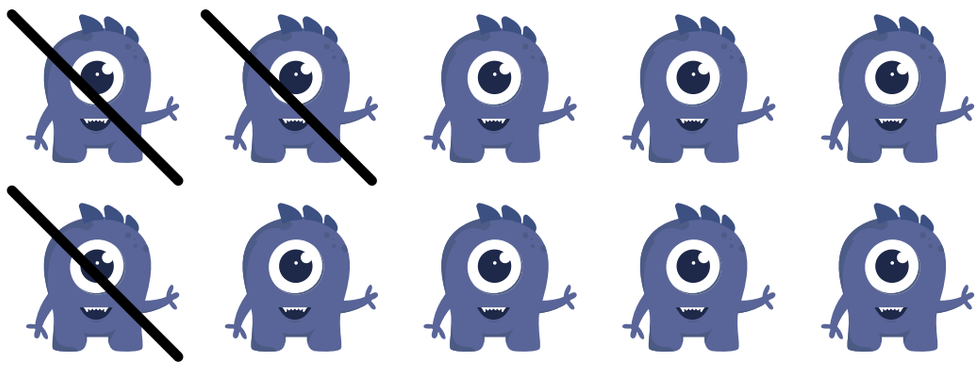

10 - 3 = ____

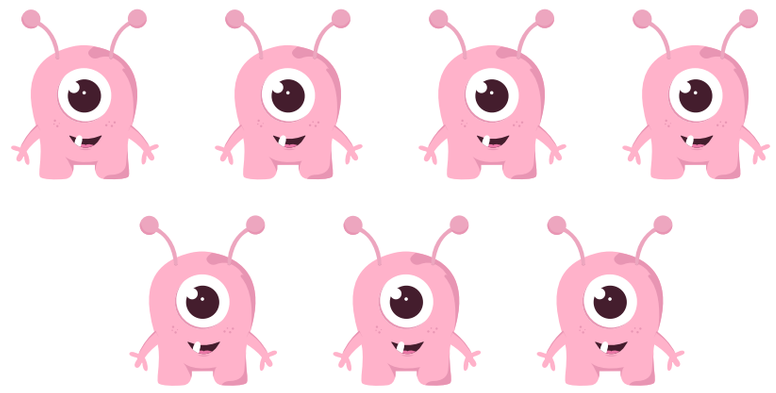

7 - 4 = ____

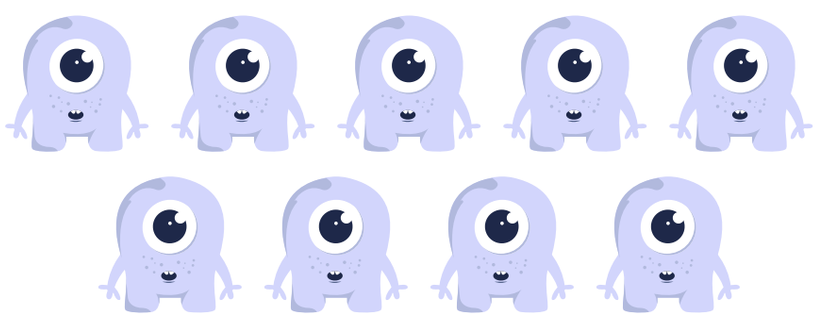

9 - 6 = ____

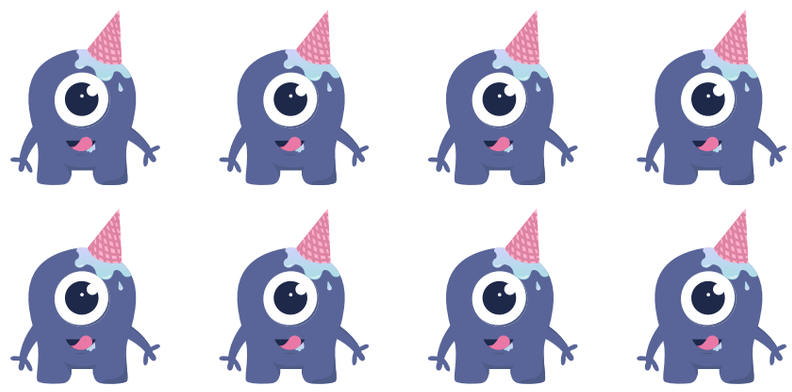

8 - 4 = ____

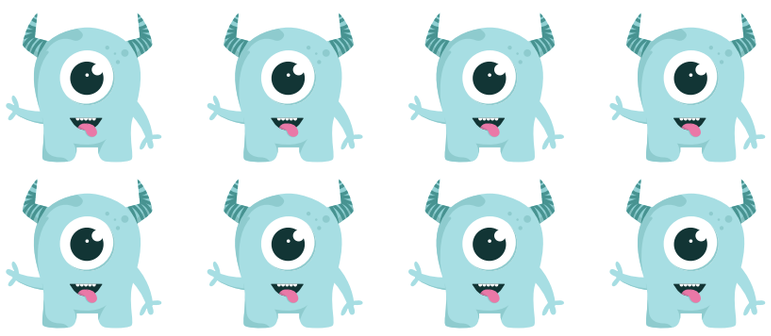

8 - 2 = ____

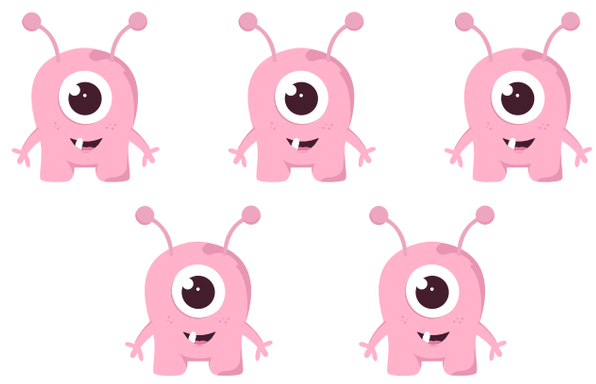

5 - 1 = ____

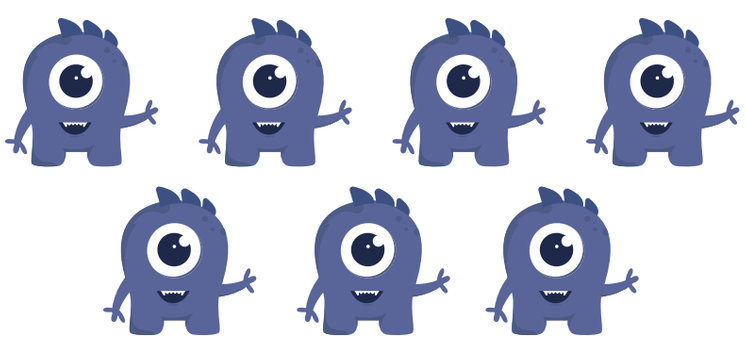

7 - 5 = ____

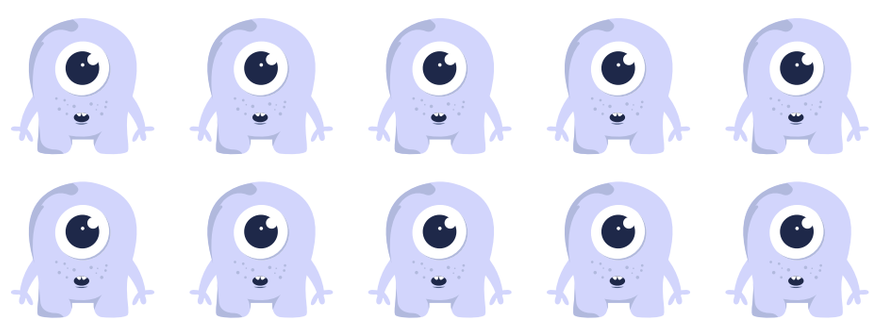

10 - 6 = ____